# Name_____

**Math Show It**
Time to 5 Minutes

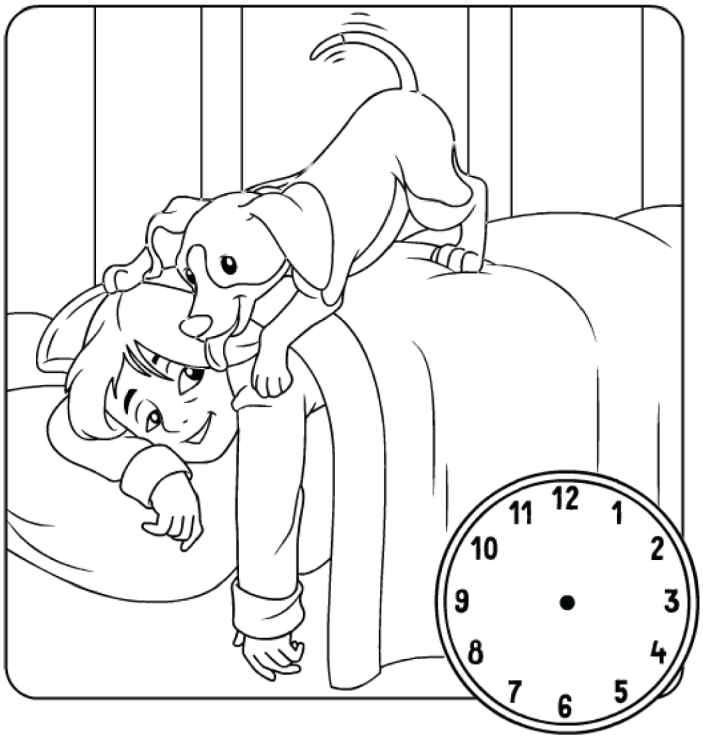

Draw the hour and minute hand on each clock.

1.

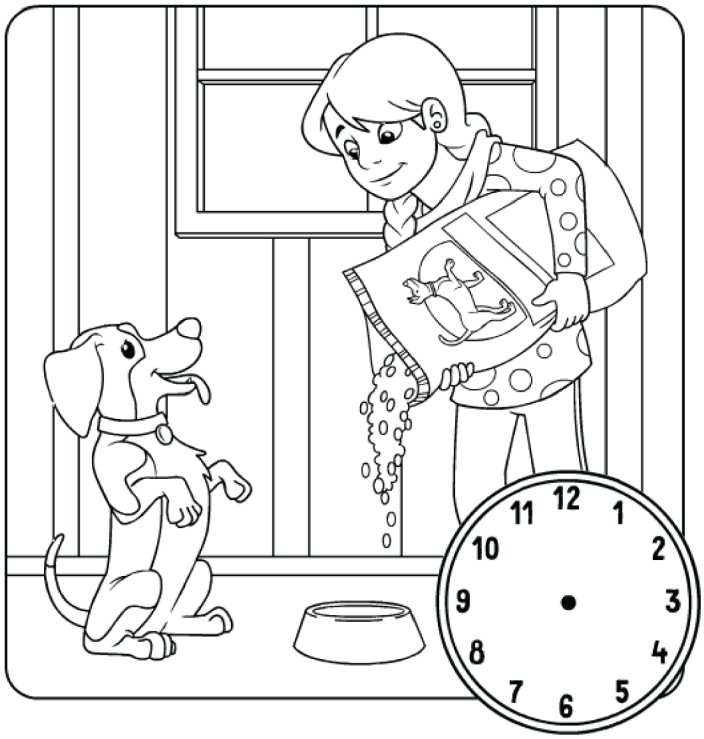

Becca's dog Scout woke her up at 8:55 a.m.

2.

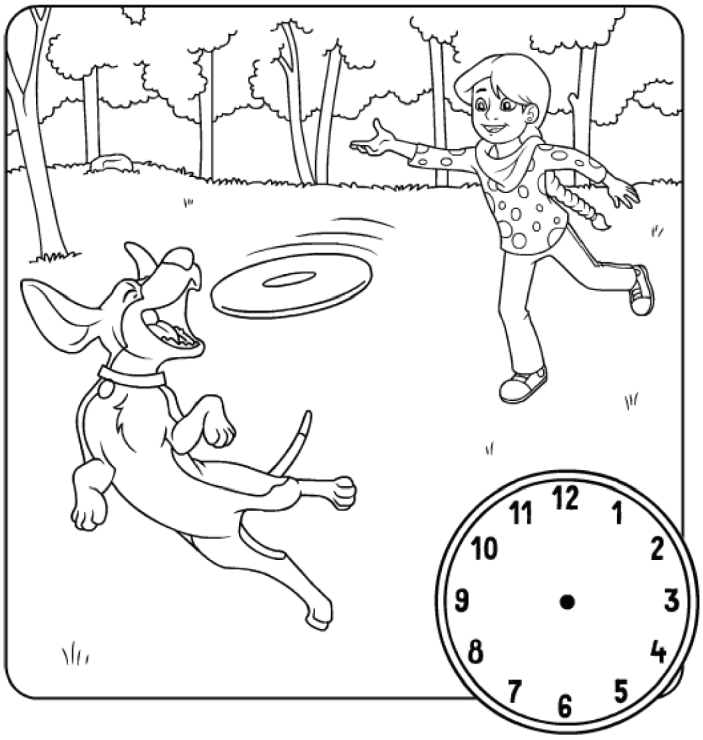

Becca fed Scout at 9:25 a.m.

3.

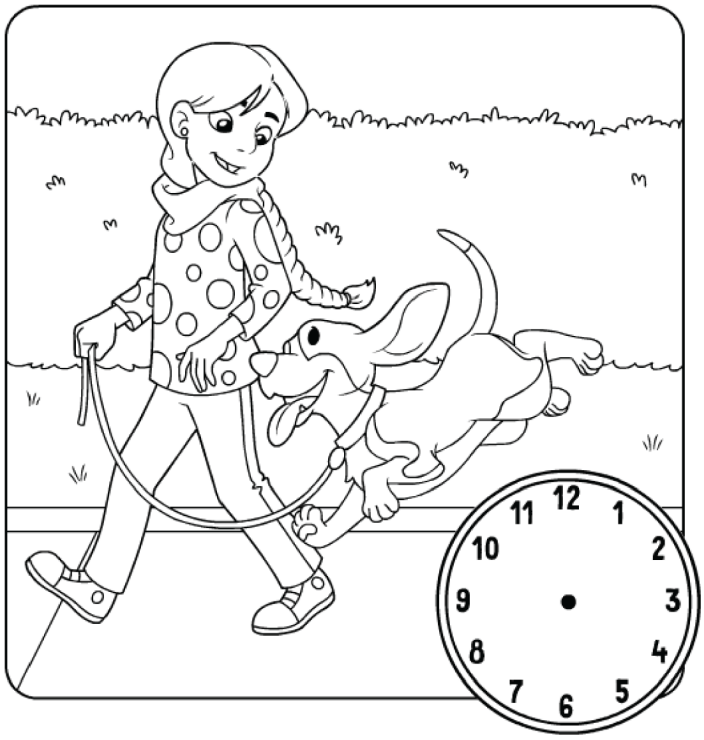

She played fetch with Scout at 3:50 p.m.

4. Becca took Scout for a walk at 6:15 p.m.

© Age of Learning, Inc. All rights reserved. Do not remove or alter this legal notice.
This ABCmouse.com printable may be reproduced for home or educational, noncommercial purposes only.

ABCmouse

abcmouse.com/printables