Name _____

Math Write and Draw
Word Problem with Objects

Read the word problem. Write a number sentence. Draw a picture to help you solve the problem. Write the answer.

Ben has 32 marbles. He gives 16 to his little sister to play with.
How many marbles does Ben have left?

Number Sentence

_____

Answer the Question

_____

Answer Key 32 – 16 = 16, Ben has 16 marbles left.

© Age of Learning, Inc. All rights reserved. Do not remove or alter this legal notice.
This ABCmouse.com printable may be reproduced for home or educational, noncommercial purposes only.