Name _____

Math

Estimating Length: inches and feet

Find each of these things around you.

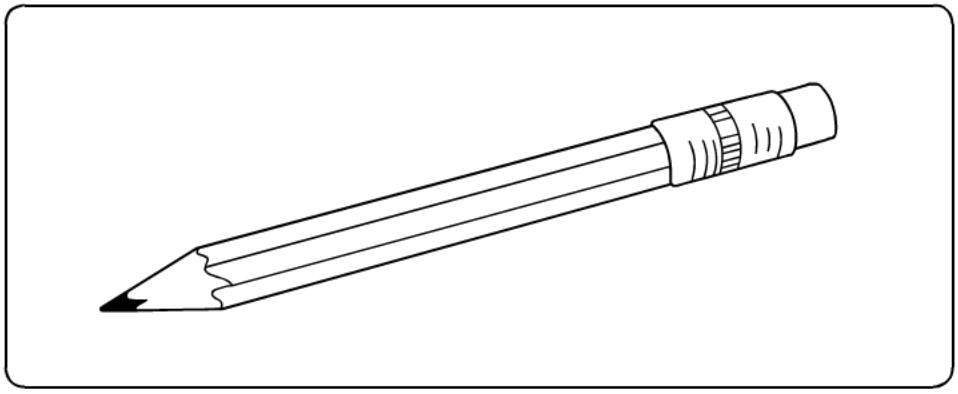

Circle the answer that shows **about** how long each thing is.

8 feet

8 inches

20 inches

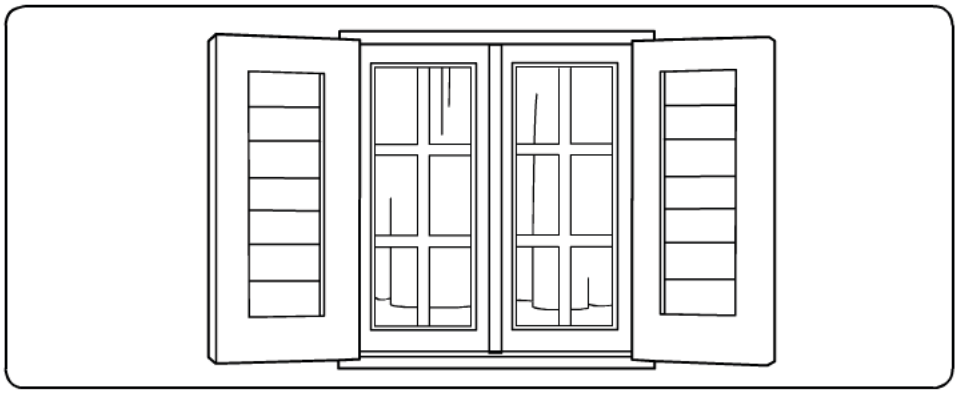

30 feet

2 inches

3 feet

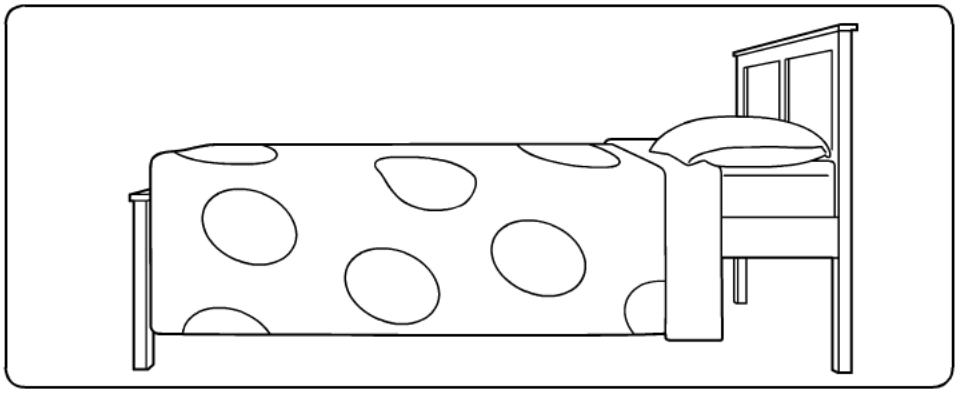

6 feet

7 inches

20 inches

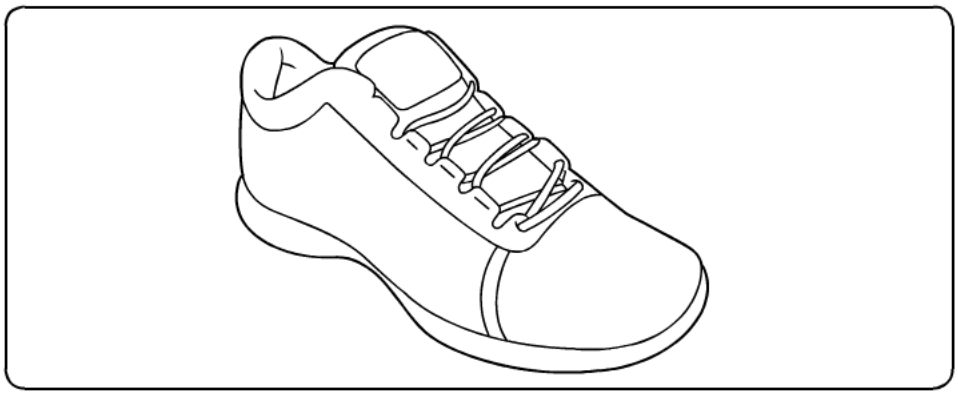

10 feet

8 inches

24 inches

ABCmouse.com®

© Age of Learning, Inc. All rights reserved. Do not remove or alter this legal notice.
This ABCmouse.com printable may be reproduced for home or educational, noncommercial purposes only.