Name _____

Math

Complete the Line Graph

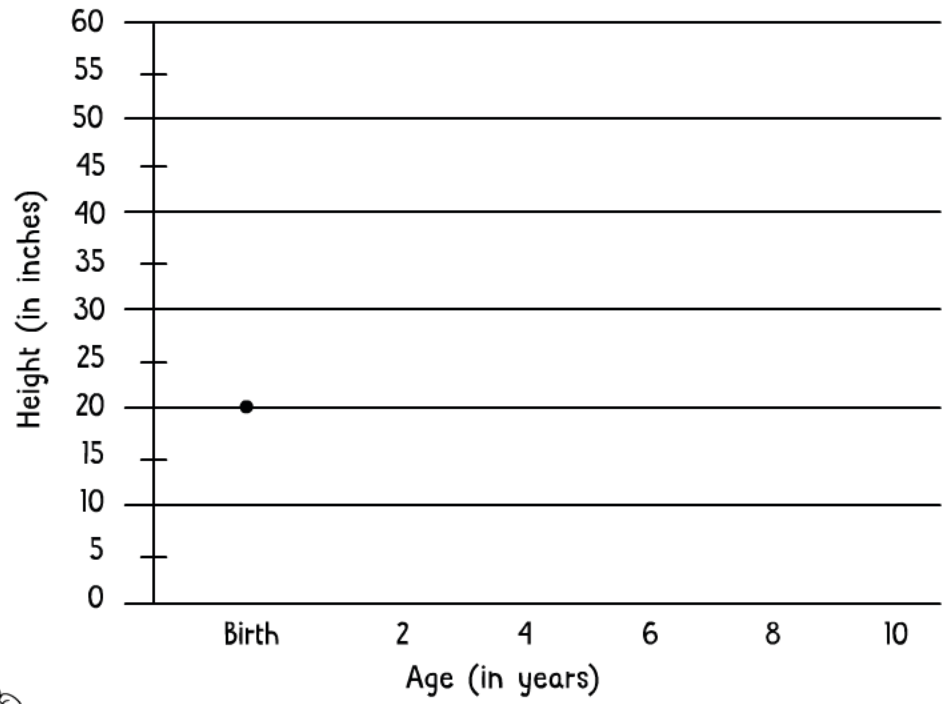

Finish the line graph using data from the table. Then answer the questions.

Ellie's Growth Chart

Age (in years)	Height (in inches)
Birth	20
2	35
4	40
6	45
8	50
10	55

1. How many inches tall was Ellie at age 4? _____

2. How many inches taller was Ellie at age 10 than age 6? _____

3. About how tall do you think Ellie was at age 3? Explain your answer. _____

_____

_____

© Age of Learning, Inc. All rights reserved. Do not remove or alter this legal notice.
This ABCmouse.com printable may be reproduced for home or educational, noncommercial purposes only.