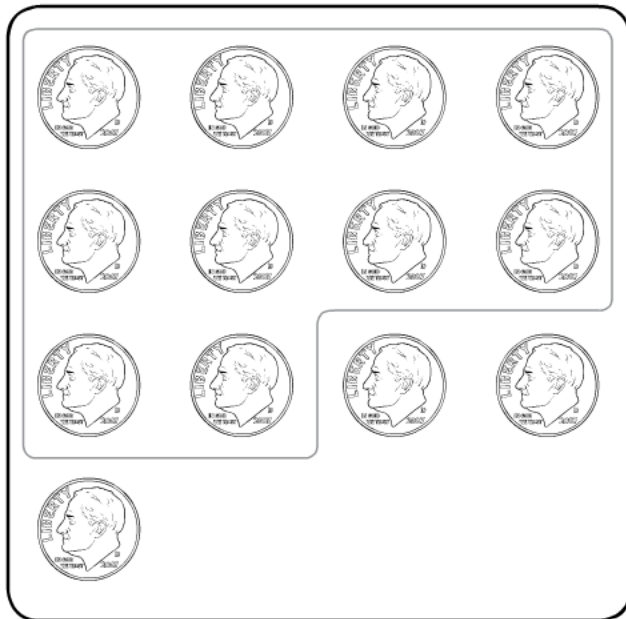



Name _____


Look at the coins. Circle the coins that make \$1. Then, add up the rest of the coins. Write the amount on the line.
The first one is done for you.



\$1. 30



\$1. _____



\$1. _____

Answer Key: 1. \$1.30 2. \$1.75 3. \$1.60