Name _____

Math Matching

Money: dollars and coins

Read the prices shown on the price tags. Draw lines to the dollar bills and coins that match.

1.

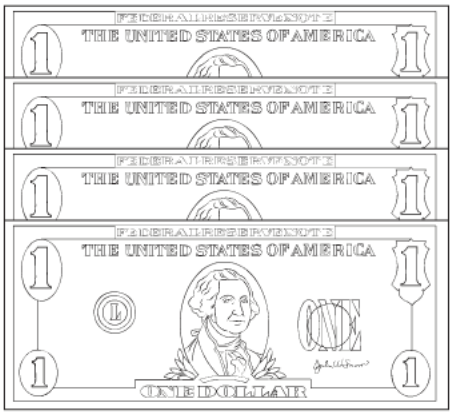

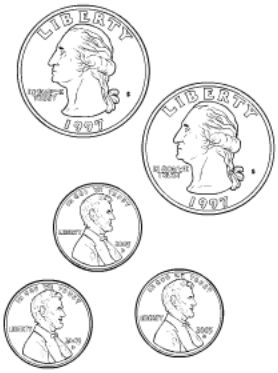

A.

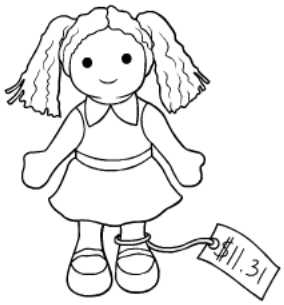

2.

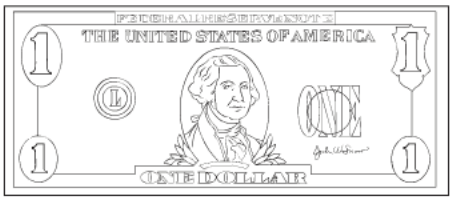

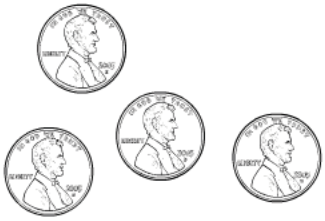

B.

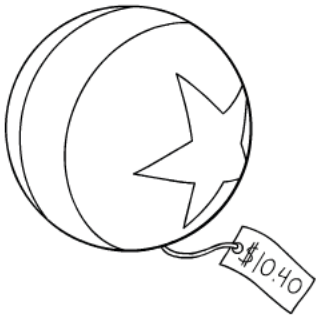

3.

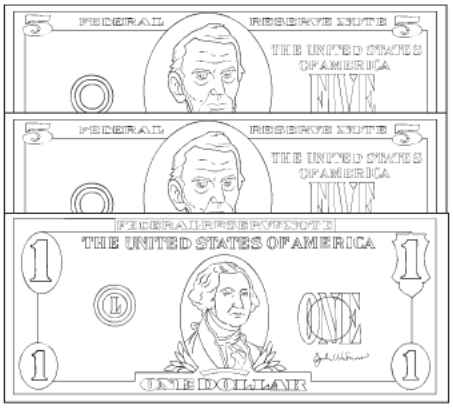

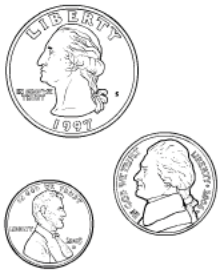

C.

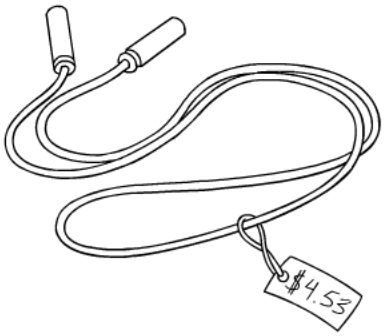

4.

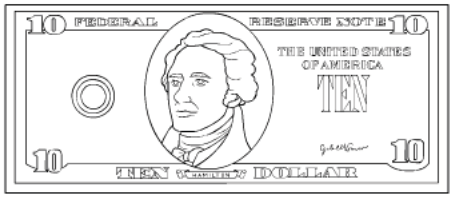

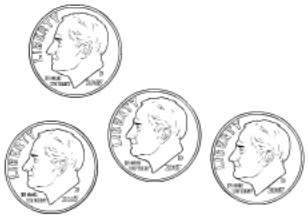

D.

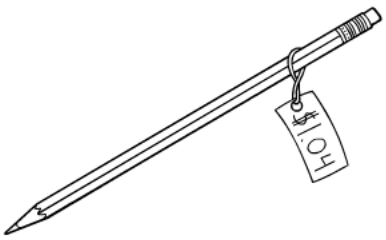

Answer Key 1. C 2. D 3. A 4. B

ABCmouse.com®

© Age of Learning, Inc. All rights reserved. Do not remove or alter this legal notice.
This ABCmouse.com printable may be reproduced for home or educational, noncommercial purposes only.

abcmouse.com/printables